FOLIE: Stammbrüche erkennen

Mathematik Bruchrechnen M 5

① Welche Brüche sind dargestellt? Schreibe deine Lösung in die Kästchen auf der nächsten Seite.

Reihe 1:

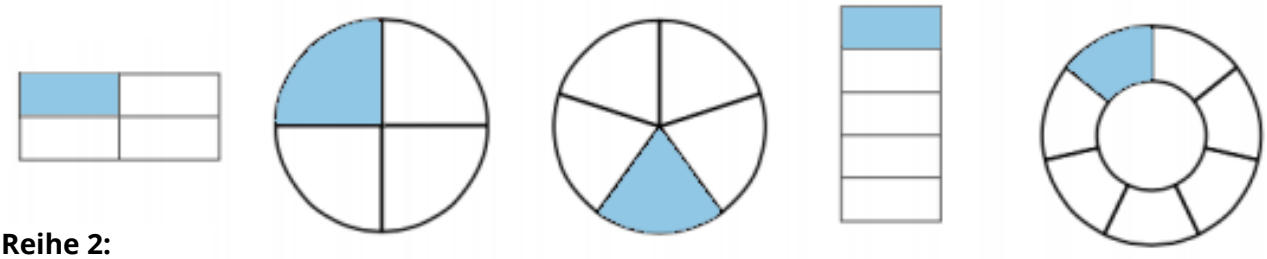

Reihe 2:

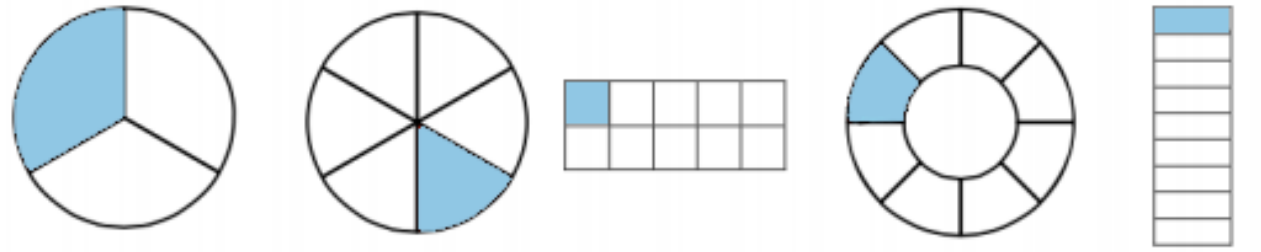

Reihe 3:

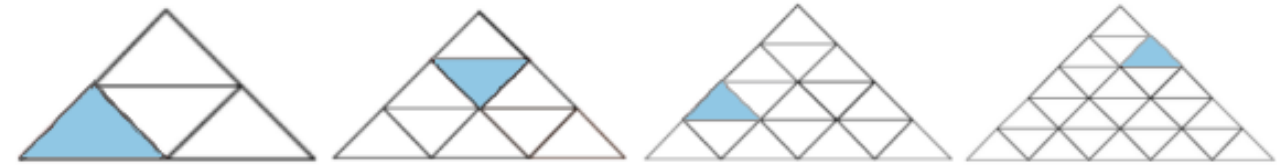

Reihe 4:

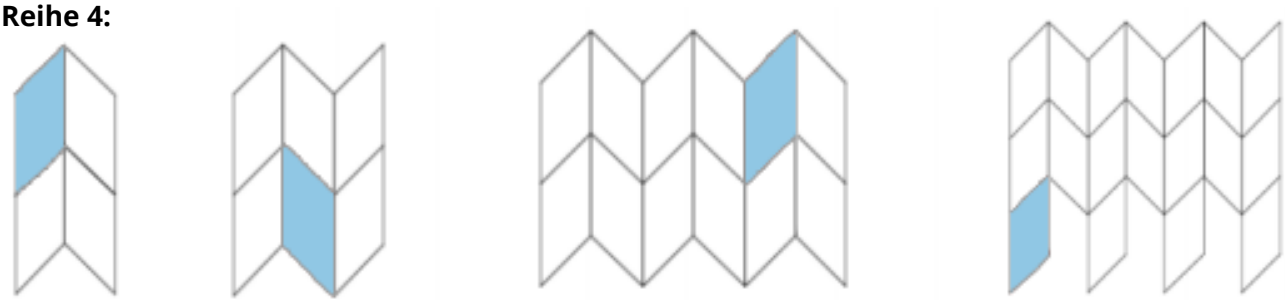

Reihe 5:

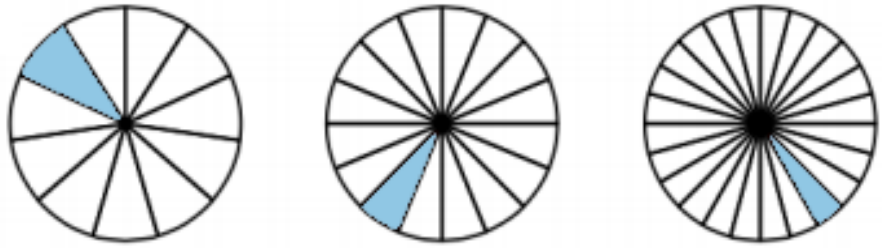

CC BY SA

FOLIE: Stammbrüche erkennen

Mathematik Bruchrechnen M 5

②

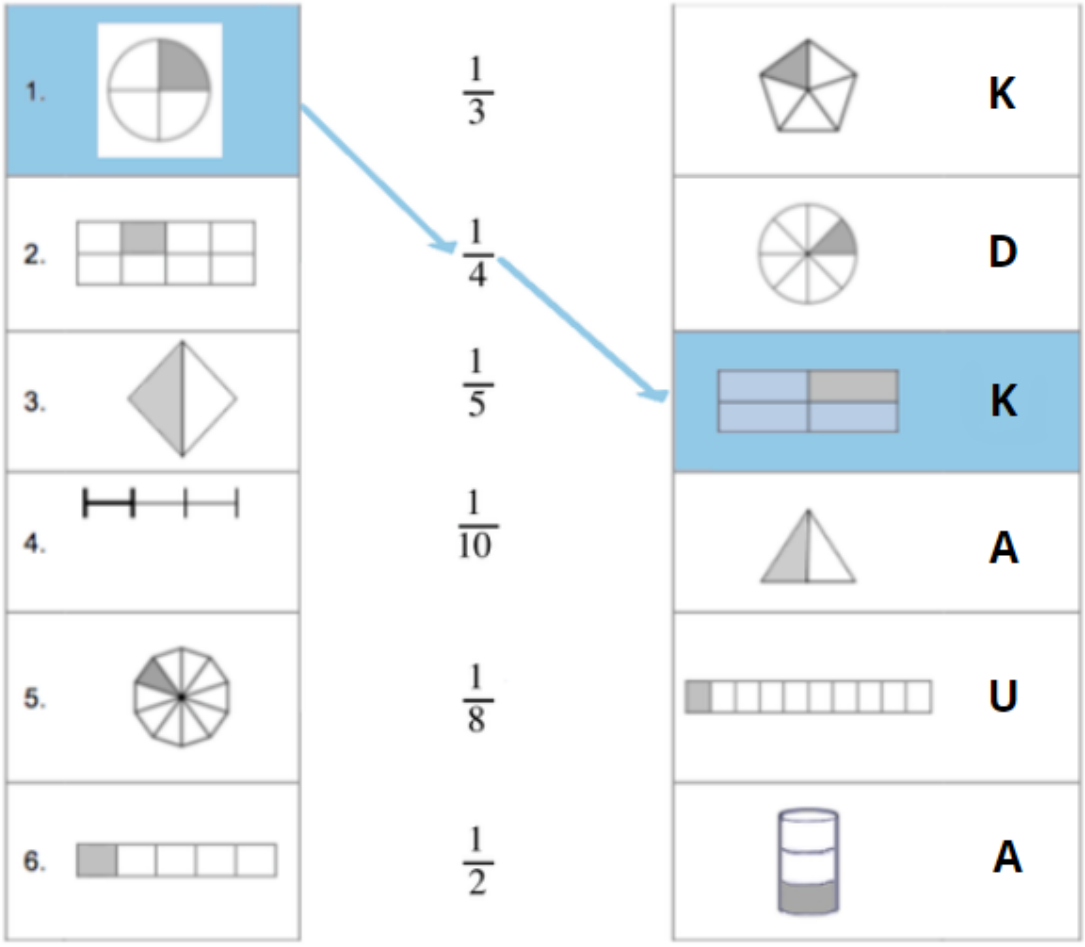

Verbinde gleiche Anteile miteinander. Am Ende erhälst du ein Lösungswort!

Nenne das Lösungswort

1 2 3 4 5 6

CC BY SA